2021 WORKSHEET 2

NUMERACY YEAR 1

Answer all the questions in your Mathematics Activity book.

1. Write the missing numbers.

1	2		4			7			

(6 marks)

2.

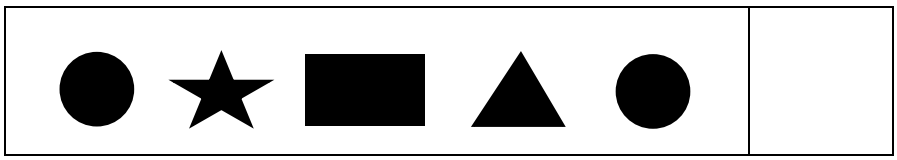

Complete the pattern given below by drawing the next picture in the given space.

(1 mark)

3. Count in 3s and fill in the missing numbers.

3			12	15				27	

(6 marks)

4. Count the pictures and circle the correct number given in the box.

a.

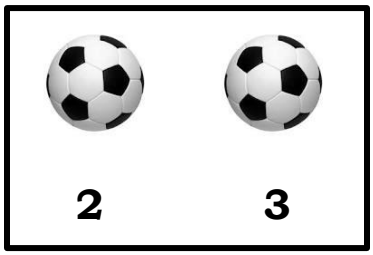

b.

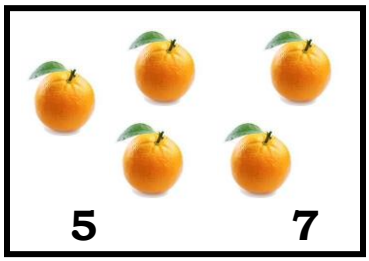

(2 marks)

/15